ORANGE GLOBAL OLYMPIAD

School Level Examination

SLE 2022

# GRADE 2

# SCIENCE

**Subject Code:** 3 0 1

**Total Questions:** 30

**Time:** 1 hour

## DO NOT OPEN THIS BOOKLET UNTIL INSTRUCTED TO DO SO

- All questions are compulsory.
- Read the instructions on the **ANSWER SHEET** and fill in your **NAME**, **CLASS** and **OTHER INFORMATION**.
- To mark your choice of answer by darkening the circles in the **ANSWER SHEET**, use an **HB PENCIL** only.
- You **MUST** record your answers on the **ANSWER SHEET** only.
- There are **30 MULTIPLE CHOICE QUESTIONS**.
  Use the information provided to choose the **BEST** answer among the four possible options. On your **ANSWER SHEET** fill in the circle that matches your answer.
- Marks are **NOT** deducted for incorrect answers.
- Return the **ANSWER SHEET** to the invigilator at the end of the examination.
- You are **NOT** allowed to use a calculator.
  You may use a ruler and spare paper for rough work.

## Section A (Logical Reasoning)

**(This section contains 5 multiple choice questions. Each question has four choices (A), (B), (C) and (D), out of which only ONE is correct.)**

1.

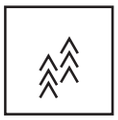

Which option shows the complete image of the given figure?

(A) 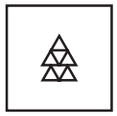

(B) 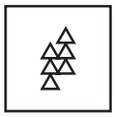

(C) 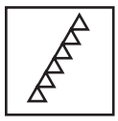

(D) 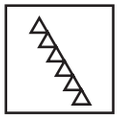

2. How is my father's mother's daughter related to me?

(A) Mother
(B) Aunt
(C) Sister
(D) Grandmother

3. Complete the pattern.

Sun : Star :: Moon : ?

(A) Light
(B) Planet
(C) Star
(D) Satellite

4. If 1 tray of eggs is equal to 2 bags of sugar, then 4 trays of eggs are equal to how many bags of sugar?

(A) 6
(B) 10
(C) 5
(D) 8

5. If △ + □ = ⬡, then □ + ⬡ is _____.

(A) 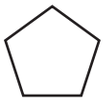

(B) 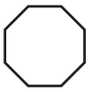

(C) 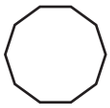

(D) None of these

## Section B (Subject Specific)

**(This section contains 25 multiple choice questions. Each question has four choices (A), (B), (C) and (D), out of which only ONE is correct.)**

6. A chair cannot move because it is a _____ thing.

   (A) non living (B) air

   (C) living (D) water

7. Which of the following is not a domestic animal?

   (A) Lion (B) Goat

   (C) Dog (D) Cat

8. We use different means of _____ to travel.

   (A) transport (B) letters

   (C) telephone (D) e-mail

9. House on wheels are called _____ .

   (A) caravans (B) huts

   (C) tents (D) stilt house

10. Clothes protect us from _____ .

    (A) rain (B) cold

    (C) heat (D) All of these

11. Muscles become strong by _____ .

    (A) playing (B) exercising

    (C) playing and exercising (D) studying

12.

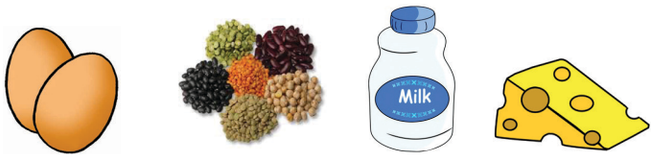

These food items are good source of _____ .

(A) carbohydrates (B) fats

(C) proteins (D) vitamins

13. You have to attend a birthday party of your friend on 25th January. Which clothes should you wear?

(A) 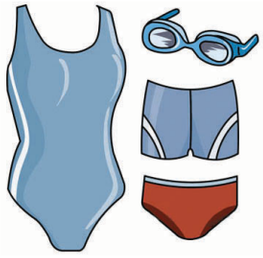

(B) 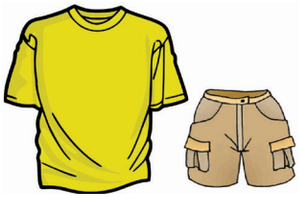

(C) 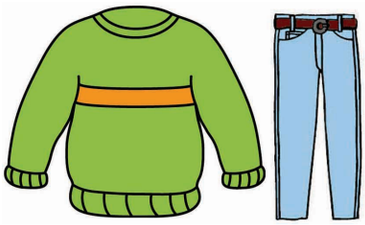

(D) 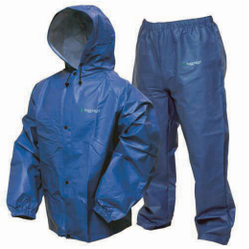

14. Some animals are used in transportation, they can carry load and run fast. Pick the animal which has both the qualities.

(A) 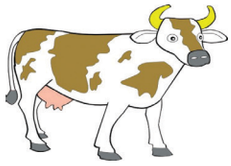

(B) 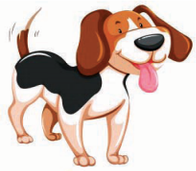

(C) 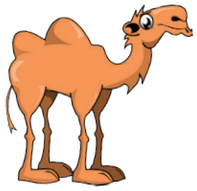

(D) 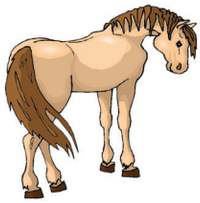

15. What should we use to sharpen our pencil?

(A) 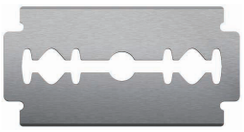

(B) 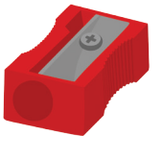

(C) 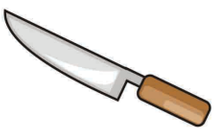

(D) 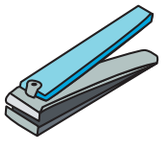

16. The leaves of a plant fold inward and droop when touched or shaken. Which plant is it?

(A) Rose (B) Neem

(C) Mimosa (Touch Me Not) (D) Mango

17. Which of the following cannot be seen?

(A) Hand (B) Air

(C) Water (D) Birds

18. Which one of the following does not grow in water?

(A) Lotus (B) Water lily

(C) Mango (D) Hydrilla

19. In which of the following festivals do people decorate their house with lights?

(A) Holi (B) Diwali

(C) Pongal (D) Raksha Bandhan

20. Which of the following traffic signal tells you to wait?

(A) Red light (B) Green light

(C) Yellow light (D) None of these

21. A camel has three _____ which protect it from sand in the desert.

(A) eyes (B) nostrils

(C) eyelids (D) ears

22. I have a weak stem, that is why I need support to stand. I provide you grapes. Which type of plant am I?

(A) Creeper (B) Herb

(C) Shrub (D) Climber

23. Leather is obtained from _____ .

(A) plants (B) trees

(C) skin of dead animals (D) hairs of dead animals

24. Which activity will help in keeping the air clean?

(A) 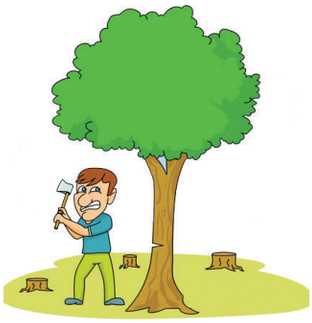

(B) 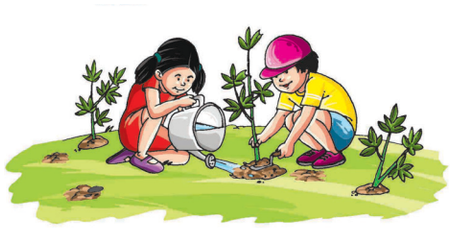

(C) Both (A) and (B)

(D) None of these

25. Select the activity that does NOT require water.

(A) 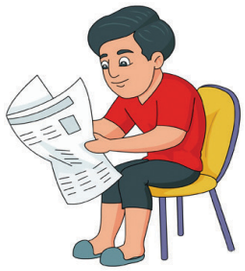

(B) 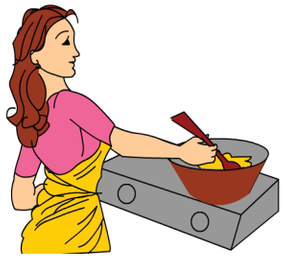

(C) 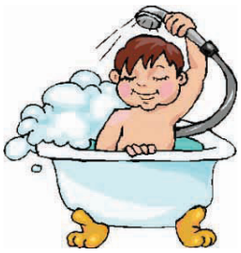

(D) 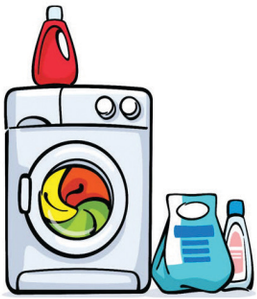

26. Which type of vehicle does not cause air pollution?

(A) Cycle

(B) Car

(C) Bike

(D) All of these

27. The Sun is the source of _____ for all living creatures.

(A) light

(B) soil

(C) water

(D) rain

28. I am a mineral. You like to apply me on your body after bath, especially in summers. Which mineral am I?

(A) Salt
(B) Chalk
(C) Coal
(D) Talc

29. The hottest planet is _____ .

(A) Jupiter
(B) Venus
(C) Mars
(D) Uranus

30. Which group of animals lives in water?

(A) Monkey, eagle, shark
(B) Squirrel, butterfly, whale
(C) Shark, whale, bat
(D) Dolphin, whale, shark